4 Figure Grid References

Ordnance Survey Maps

- The horizontal lines that run across a map are called **northings**
  - they increase in value as they go up the map from the bottom.

- The vertical lines that run across a map are called **eastings**
  - they increase in value as they go across the map from left to right.

4 – figure grid reference

It is straightforward to find a specific place using a grid reference.

Grid references are easy if you can remember that you always have to go **along the corridor** before you go **up the stairs**.

- To find the number of a square first use the eastings to go along the corridor until you come to the bottom left-hand corner of the square you want. Write this two-figure number down.
- Then use the northing to go up the stairs until you find the same corner. Put this two-figure number after your first one and you now have the four-figure grid reference.

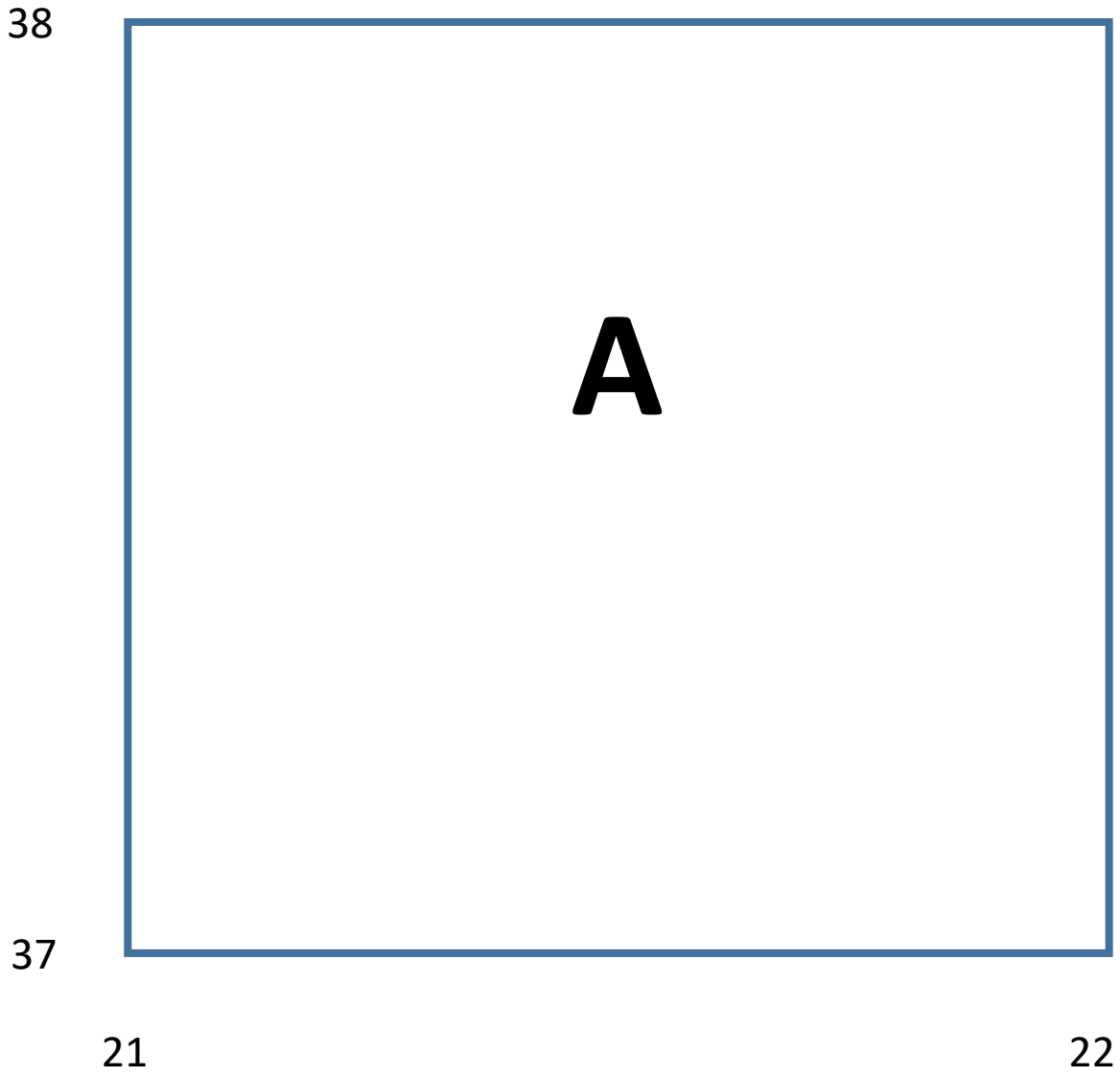

A= 21,37

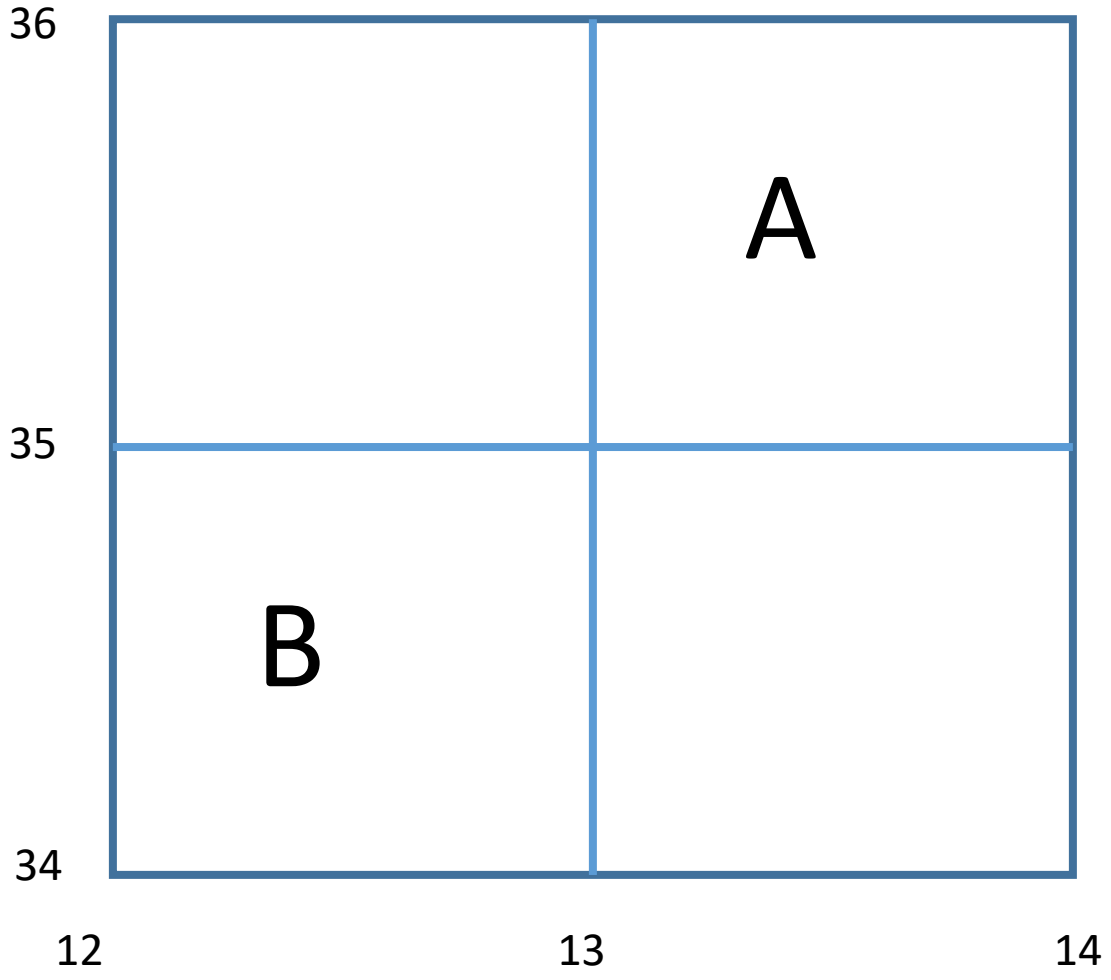

A= 13,35

B= 12,34

4 Figure Grid References Exercise

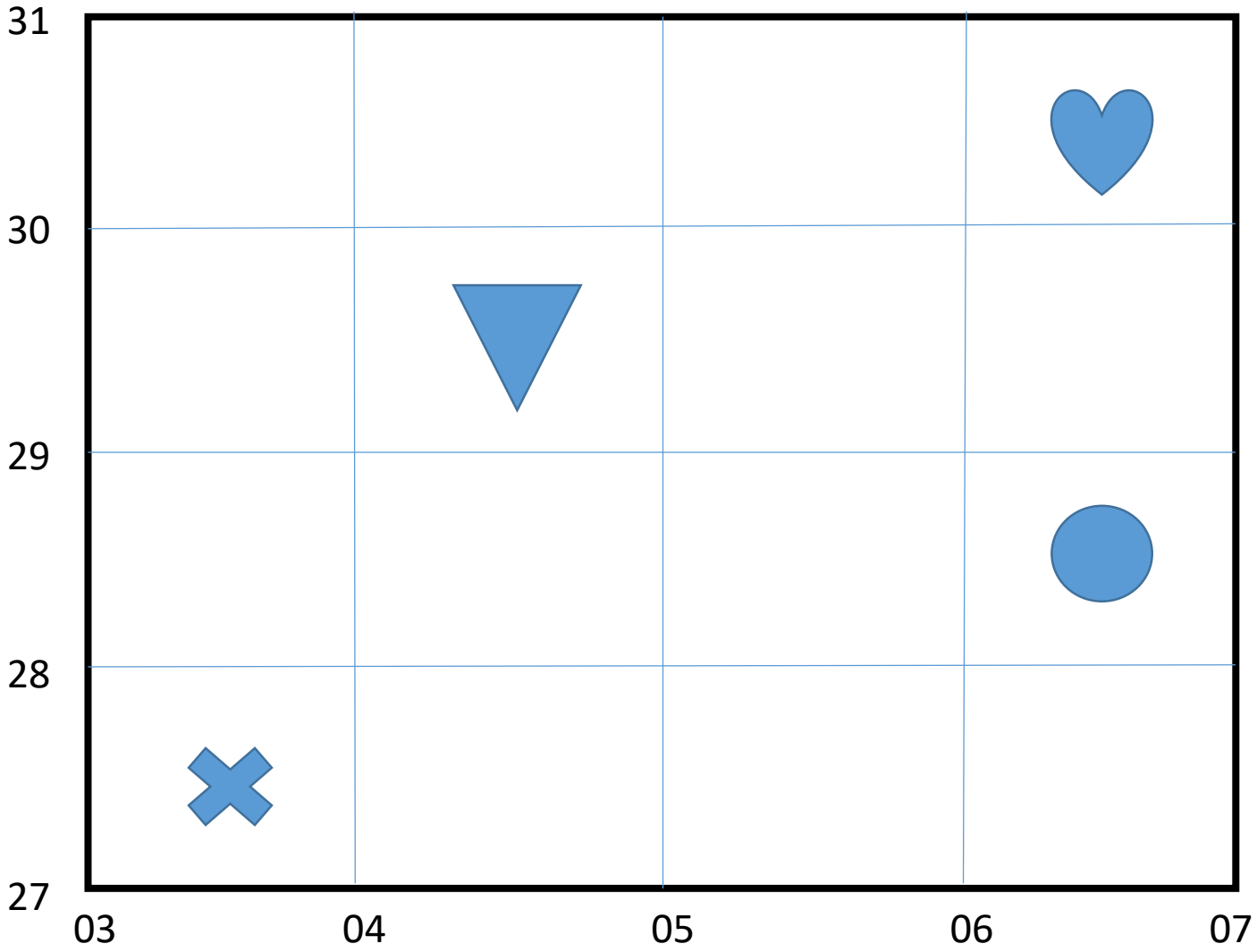

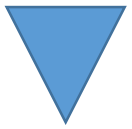 = _____, _____

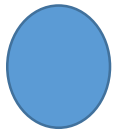 = _____, _____

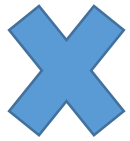 = _____, _____

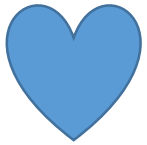 = _____, _____

Exercise Answers

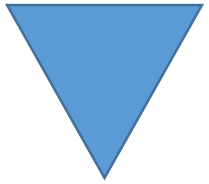

= 04,29

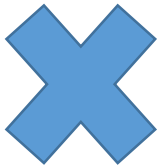

= 03,27

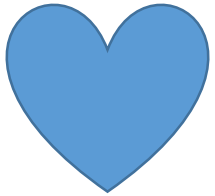

= 06,30

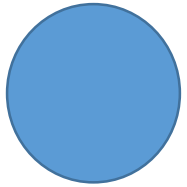

= 06,28